FIGURE E SPAZI

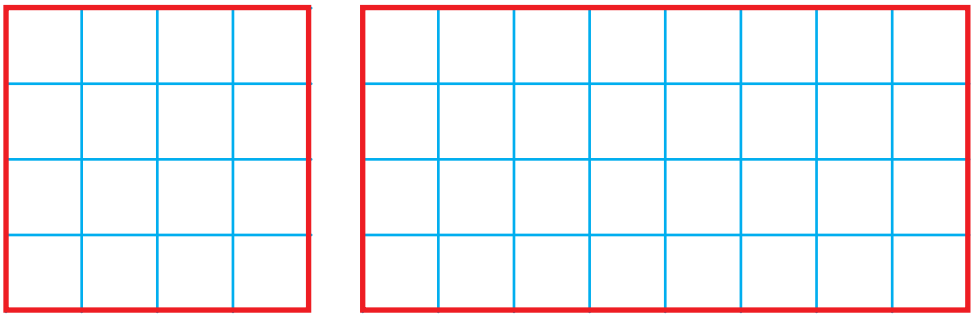

Ogni forma e figura dentro il suo confine occupa uno spazio che posso misurare

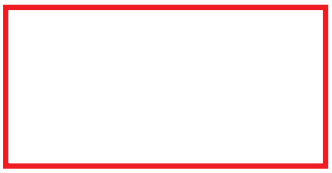

Apro la figura e misuro il suo confine

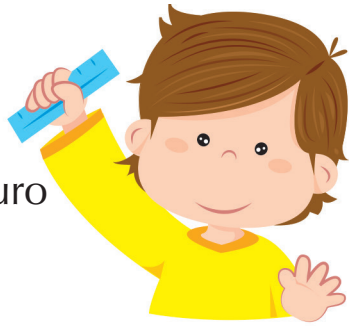

4 + 8 + 4 + 8 = 24

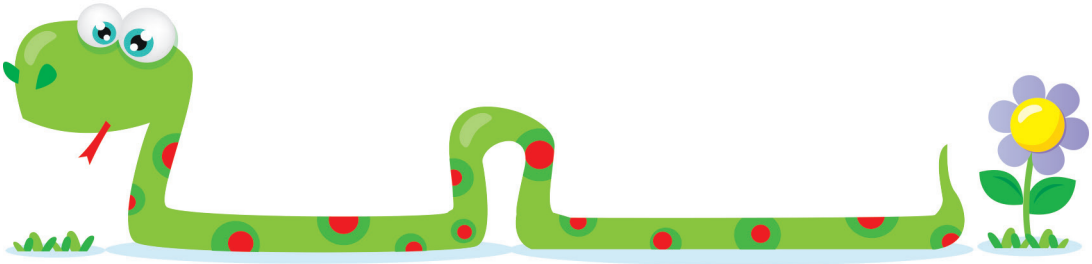

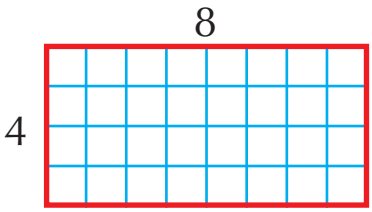

Conto con i quadretti lo spazio che occupa la figura

8 x 4 = 32 ☐